Maa Bharti
a CBSE school

Class – III
Holiday Assignment 2020-21

Dear Children.

- You Matter us most and we All Miss You!!!
- Stay Safe
- Be Kind to your Family
- Get Creative

"This too shall pass. And we will pick up right where we left Off!"

Summer Vacations are at our doorsteps. Holidays are a well-deserved opportunity to relax and rewind by indulging in activities that are pleasurable at the same time educative. We would like to thank all of you for making online classes and virtual Assessment a success. You are going to enjoy your holidays. It's a sincere request to all to complete holiday projects and home assignments on time. Engage yourself whole heartedly as you will learn a lot through it. Practice your hobbies or Inculcate new hobbies. Do a lot of Reading-can be newspapers, magazines, books or novels. Watch English news daily in order to equip yourself with the information and facts to be used as content in the writing skills.

Summer Holidays Homework is an Initiative on our part, to inculcate Innovativeness, creativity and interest in the tasks assigned to our students. It will not only enable them to recapitulate what was taught but will also help them to connect themselves to the various learning processes. Parents, please ensure that your child complete the assignment neatly.

In this pandemic time you need to prevent yourself from COVID-19 infections by following these simple measures:

1. Practice hand hygiene frequently.
2. Maintain respiratory hygiene and wellness.
3. Maintain at least a 1 meter distance between yourself and others.
4. Wear a three layer mask every time; you are going out without fell.
5. Boost your immunity through nutritious food, yoga and exercises.
6. Read and Revise the Course covered in the virtual classes.
7. Understand the concepts and practice questions.

8. Complete your pending assignments.(if any).

9. Take good care of your health and hygiene.

10. Avoid heavy and oily food and increase intake of fresh fruits and water to keep you well hydrated and energetic.

General Instructions

- All the work should be hand-written.
- Original drawings / illustrations and creative use of material will be appreciated.
- Present your work in any single copy with your name and class clearly written at the top.
- The work will be evaluated for all the subjects on the following parameters.

    1. Idea and content
    2. Presentation
    3. Ability to answer the questions
    4. Innovativeness
    5. Creativity

Hindi

प्रश्न 1. पाठ 2 एवं 3 से कॉपी में लिखवाये गए नवीन शब्दों में से कोई **5-5** शब्द लिखिए।
प्रश्न 2. पाठ 2 एवं 3 से दिए गए शब्दों के अर्थ लिखिए-

1 घनिष्ट	4 घमंड
2 गवाह	5 अभिवादन
3 इंकार	6 कारागार

प्रश्न 3. आपकी पुस्तक की कविता "**पर्वत**" में प्राकृतिक चीजों का वर्णन किया गया है? उनमें से किन्हीं **दो** प्राकृतिक चीजों के चित्र बनाइकर उनमें रंग भरें और कविता को सस्वर याद करें।
प्रश्न 4. तेनालीराम ने सबसे मीठी और सबसे कड़वी चीज क्या बताई?

प्रश्न 5.

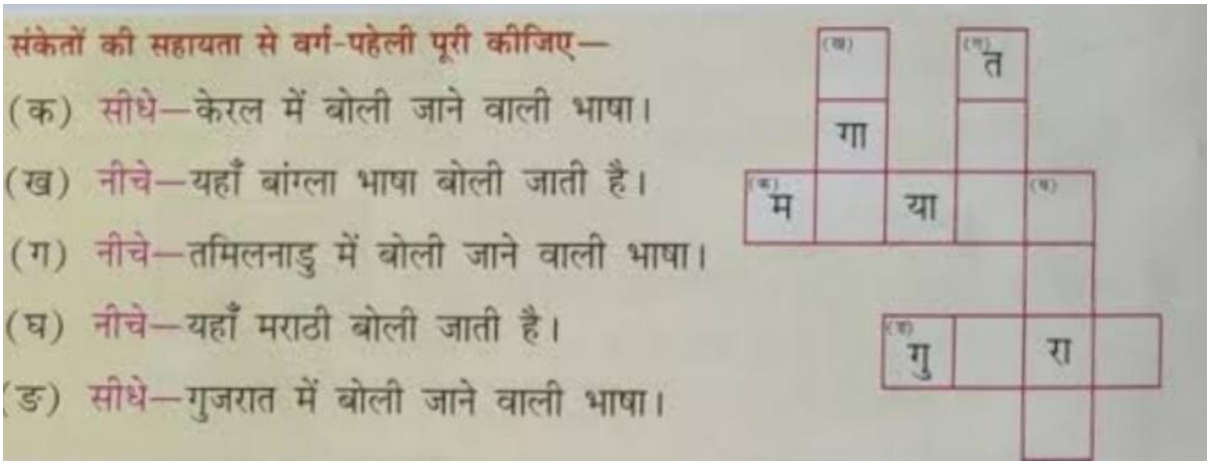
संकेतों की सहायता से वर्ग-पहेली पूरी कीजिए—

(क) सीधे—केरल में बोली जाने वाली भाषा।

(ख) नीचे—यहाँ बांग्ला भाषा बोली जाती है।

(ग) नीचे—तमिलनाडु में बोली जाने वाली भाषा।

(घ) नीचे—यहाँ मराठी बोली जाती है।

(ङ) सीधे—गुजरात में बोली जाने वाली भाषा।

प्रश्न 6

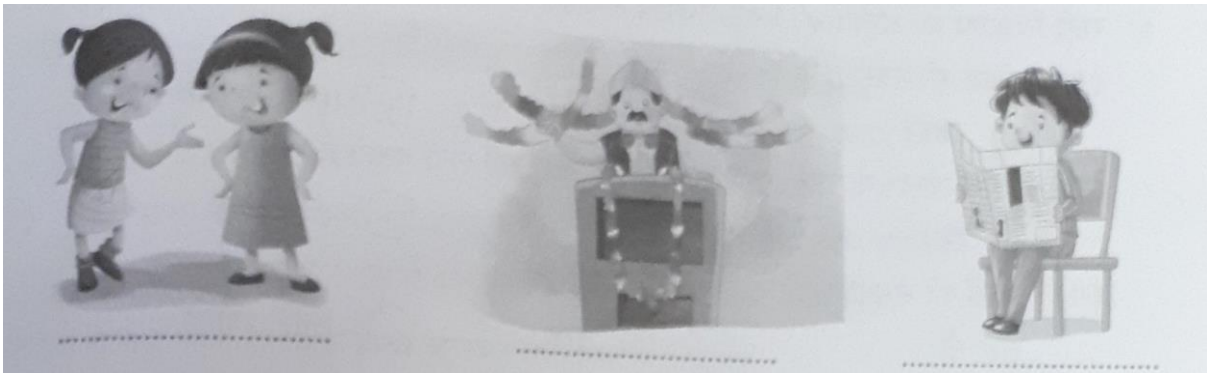

चित्र को देखकर भाषा का रूप लिखिए-

प्रश्न 7 21 से 35 तक **हिंदी** में गिनती लिखिए।
प्रश्न 8 सुलेख-पुस्तिका मे आरंभ के **सात** पृष्ठ सुंदर लिखावट में लिखिए।
प्रश्न 9 "स्वयं का परिचय" **पाँच** पंक्तियाँ में लिखिए।
प्रश्न 10 दिए गए शब्दों से **एक-एक** वाक्य बनाइए-

1 वाणी
2 शिक्षा

English

1. Make a collage of any four characters of chapter 3 of your English text book. (Lion Becomes the King of Beasts)
2. Learn and write all the word meanings done in your English Text copy of Chapter 1 and 3 and decorate the page beautifully.
3. Unscramble the following words of your chapters:
   A. erohcs
   B. nagro
   C. arlupop
   D. esingocer
   E. draziw
   F. worceracs
   G. tersnom
   H. astseb
4.

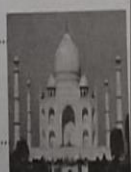

Rewrite the following groups of words as sentences. Begin the sentence with a capital letter and end with a full stop.

(i) raining outside is it

.....

(ii) shines at night the moon

.....

(iii) help please to me door the open

.....

(iv) late train is very the today

.....

(v) Agra is the Taj Mahal in

.....

5.

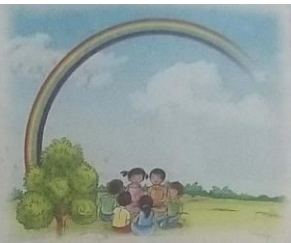

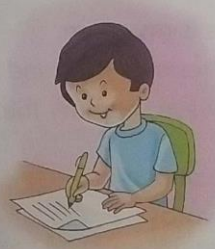

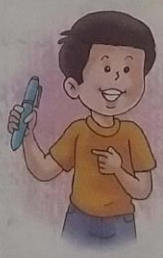

Tick (✓)the group of words that form a sentence. Cross (X)the ones which are not.

1. Come and sit here.
2. One give ball me.
3. A rainbow has seven colours.
4. Rain heavy sun light.
5. Show me your book!
6. I go for a morning walk everyday.
7. I wrote letters to my friends.
8. Today is my birthday.
9. I like to eat chocolates.
10. I invited my friends to the party.
11. Open the window!
12. Sit down.
13. Pen my blue is
14. Is the baby sleeping?
15. Not walk in the sun.

6.

Fill in the blanks using 'to' or 'too' appropriately:

I like _____ skate.

We were _____ scared _____ dive.

Do you want _____ play a game?

He walks _____ school.

It is _____ hot _____ run.

7.

Write one more noun in each group.

(i) apple	banana	orange	.....
(ii) eye	nose	mouth	.....
(iii) cricket	hockey	tennis	.....
(iv) tiger	elephant	lion	.....
(v) bus	car	bike	.....

8.

Answer the following questions.

1. Name the months that begin with the letter M.

.....

2. Name the months that end with the letter Y.

.....

Name the month that comes before October.

.....

Name the month that comes after June.

.....

9.

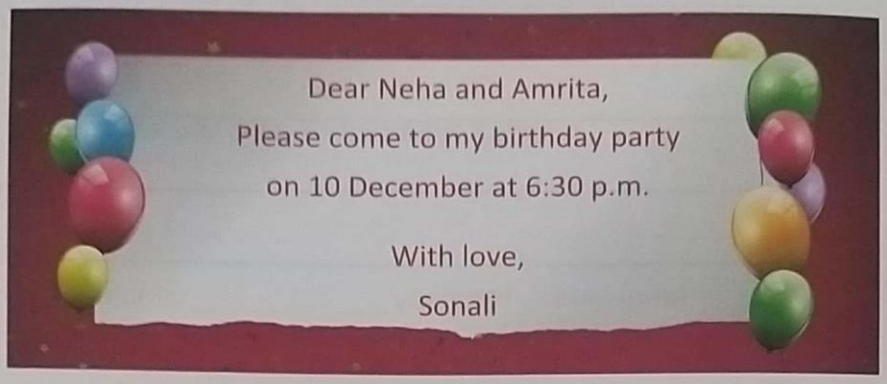

C Here is an invitation card Sonali sent to her friends.

Now make an invitation card for your own birthday party.

10. Do 10 pages of cursive writing in your English writing book.

Maths

Tick (√) the correct answer.

1. Two thousand two hundred twelve is written as:

   (a) 212 (b) 2221 (c) 2212 (d) 2012

2. 9000 + 90 + 9 = _____

   (a) 9009 (b) 9999 (c) 1990 (d) 9099

3. In 2897, the face value of 8 is:

   (a) 800 (b) 8 (c) 80 (d) 8000

4. The smallest 4-digit number is:

   (a) 1111 (b) 1001 (c) 1011 (d) 1000

5. 2111 is 1 less than:

   (a) 2120 (b) 2222 (c) 2012 (d) 1000

6. Which number has 7 in the hundreds place ?

   (a) 3796 (b) 7954 (c) 1217 (d) 3476

7. The place value of the digit 5 in 3005 is:

   (a) 500 (b) 50 (c) 5 (d) 5000

8. Which of the following sets of numbers is in the correct ascending order ?
   (a) 6576, 6657, 6675, 6567, 6765
   (b) 6567, 6657, 6756, 6675, 6765
   (c) 6567, 6576, 6657, 6675, 6756
   (d) 6576, 6567, 6657, 6756, 6765

9. The biggest 4-digit number is:

   (a) 9099 (b) 9999 (c) 1999 (d) 9990

10. What comes before 5056?

    (a) 5055 (b) 5155 (c) 5505 (d) 5555

Science

Q.1 Which part of the plant attracts insects?

Q.2 All the food chains begin with _____.

Q.3

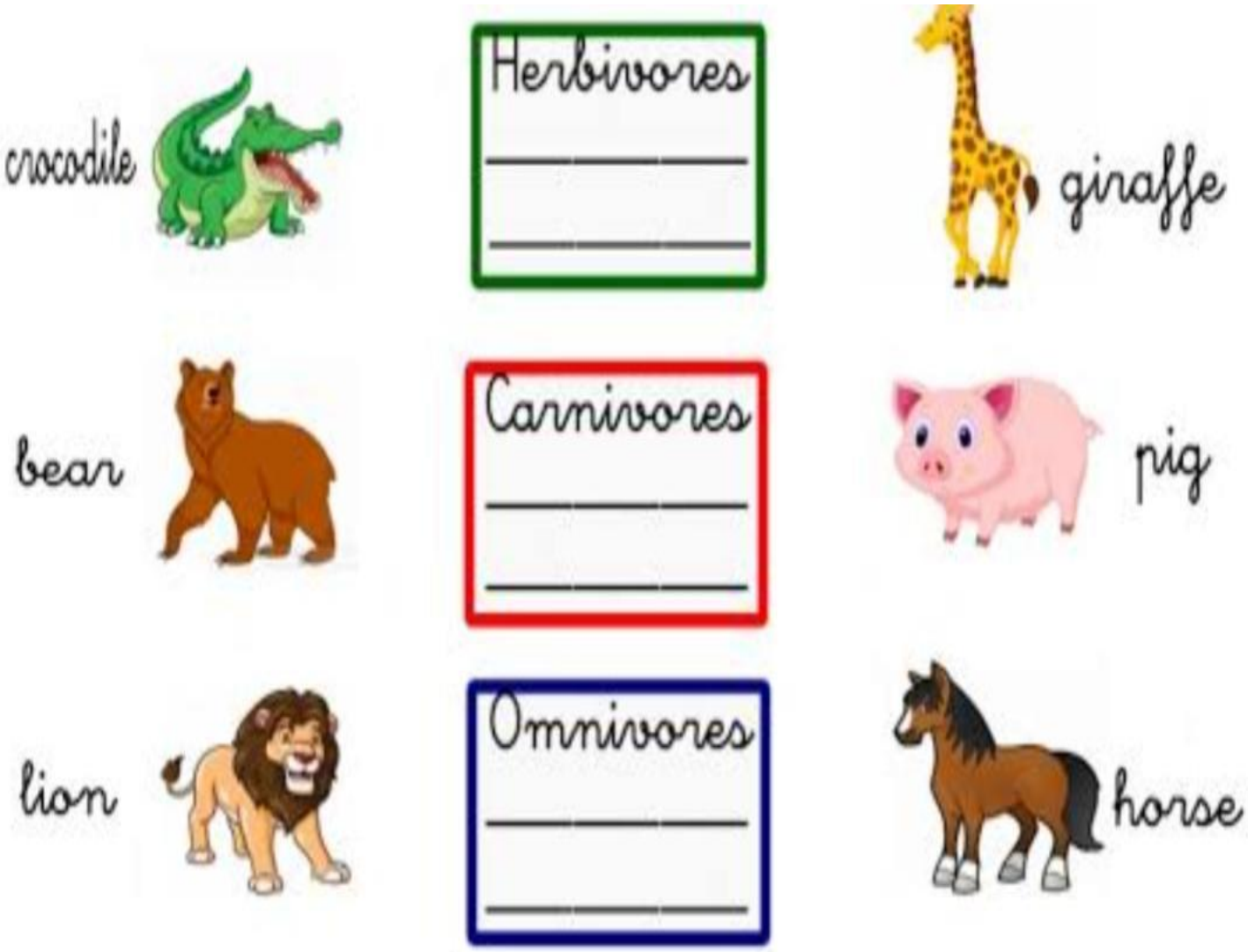

Classify the following animals in herbivores ,carnivores and omnivores.

Q.4

5 Senses

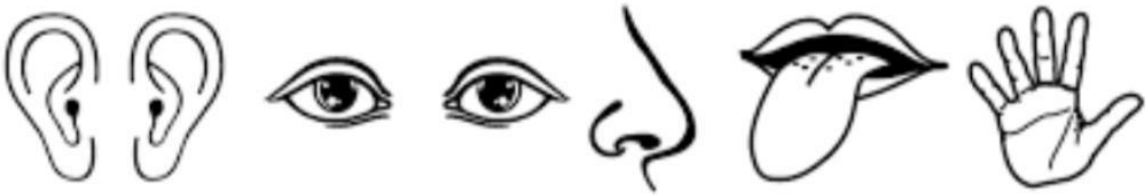

I use my _____ to see.

I use my _____ to smell.

_____ are used to hear sounds.

My _____ can touch things.

I use my _____ to taste.

Q.5

Fill in the blanks with correct answers.

1. _____ things can breathe. 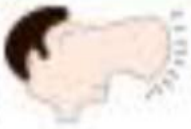
a) Living b) Nonliving

2. _____ things do not eat.
a) Living b) Nonliving

3. Car 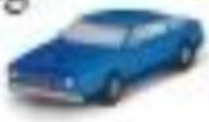 is an example of _____ thing.
a) living b) nonliving

4. _____ things can grow and change.
a) Living b) Nonliving

5. Plants, 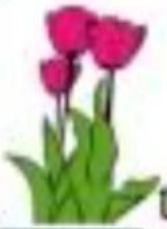 trees 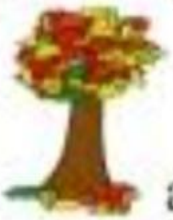 and animals 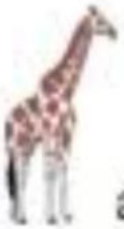 are _____ things.
a) living b) nonliving

6. Balls, bats and clothes are _____ things.
a) living b) nonliving

7. _____ things can sense. 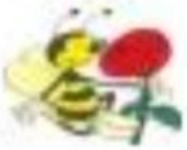
a) Living b) Nonliving

Q.6

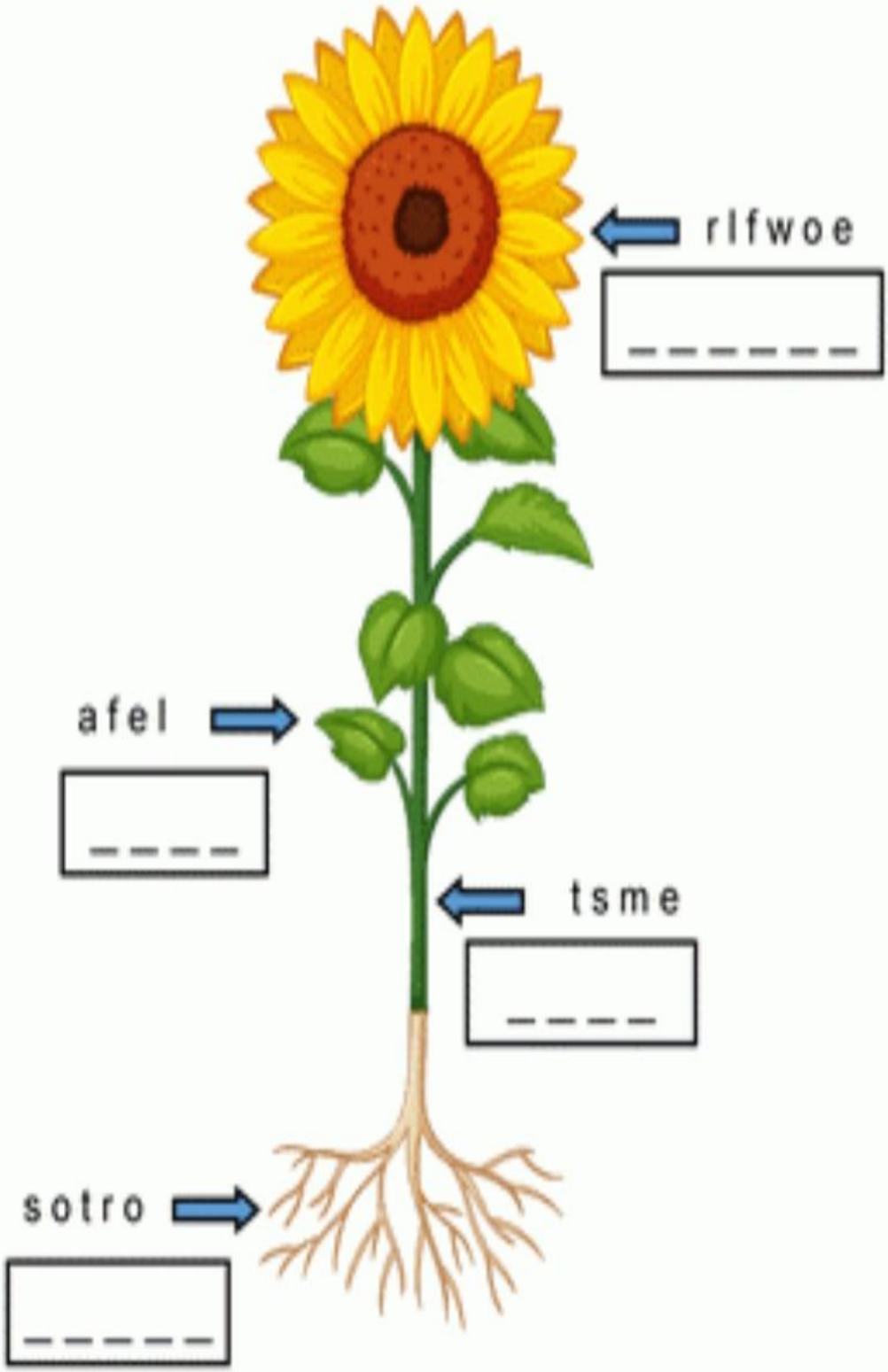

Label the parts of a plant.

Unscramble the letters to name the different parts of a plant.

Q.7 ACTIVITY: Do and learn

Grow a plant

Materials required: Broken cup/mug/jar (to put soil and grow plant), gram seeds, water.

Steps:

- Take the container of your choice and put soil in it.
- Sow some gram seeds in it and water it.
- Put it at a place where it can get sufficient sunlight.
- Water it regularly and observe.
- You will see tiny plantlets (baby plants) coming out of the soil after some days.

SST

Q.1 Fill in the blanks.

1._____ years time is a decade.

2.There are ____ stages of growth.

3._____ pillar has four lions .

Q.2 Match ups.

1.National Tree	Mango
2.National Fruit	Tiger
3.National Animal	Lotus
4.National Anthem	Banyan
5.National Flower	Jana Gana Man

Q.3 True Or False.

1.Old stage is the first stage of growth.

2.The Chakra has 24 spokes.

3.People of a country are called citizens.

Q.4 Answer the following questions.

1.What is a joint family?

2.Who wrote our National Anthem?

Q.5 Read the "chapter 1 Life ,Yesterday and Today "carefully and frame five questions from the chapter.

Q.6

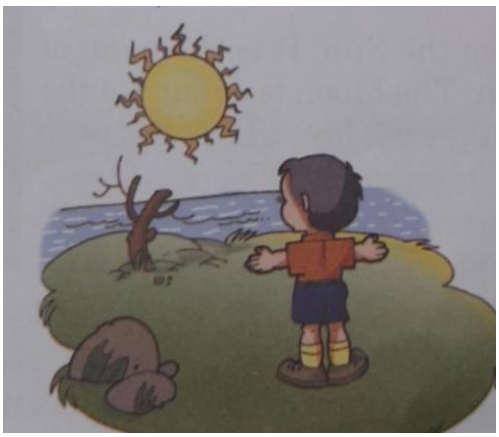

You know that the sun rises in the East.If you stand facing the Sun in the morning:-

a) Which direction will be behind you?

b) Which direction will be to your left?

c) Which direction will be to your right?

d) Which direction will be to your front?

Q.7Draw the picture of any four national symbols of India and colour it.

GK

Q.1 Read the bird superlatives and name them:-

1.Fastest bird-

2.Smallest and lightest bird-

3.Bird with longest beak-

4.Bird with the best night version-

Q.2 Identify the group names of Birds:-

1.Penguins-

2.Owls-

3.Peacocks-

Q.3 Match the following male with their female:-

1.Dog	Cow
2.Stallion	Bitch
3.Bull	Mare

Computer

Q.1 Fill in the blanks:-

1. The processing of instructions is done by the_____.

2.The_____ key should be turned on to use the numeric keypad.

3.Tge background picture on the desktop is called the_____.

Q.2 True/False

1.You cannot change the picture on the desktop.___

2. The spacebar key is the longest key on the keyboard.___

3.A DVD can store more data than a CD.____

Q.3 Give the full form of the following.

1.IPO-

2.ALU-

3.DVD

Q.4 Draw a diagram of a keyboard and colour it.

*****